Digitales Bildsignal | Röske | Name _____

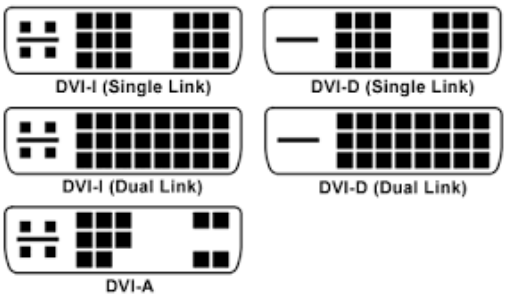

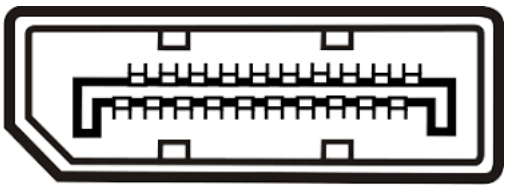

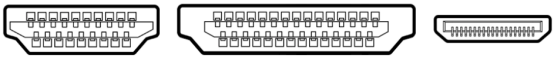

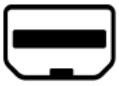

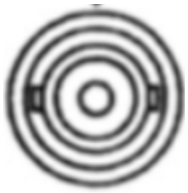

Benennen Sie die jeweiligen Schnittstellen! Welche Aussagen kann über Beschaffenheit von Stecker und Buchse getroffen werden? Machen Sie Angaben zu Leitungslängen, Frameraten, Auflösungen, Kopierschutz.